Shape Algebra Boxes

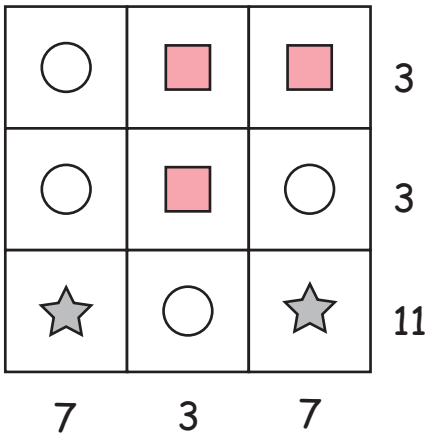

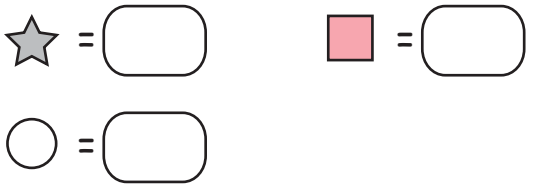

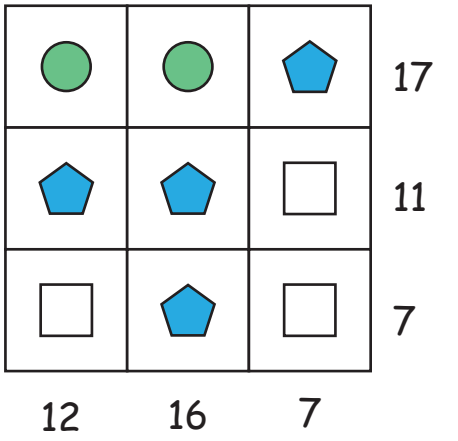

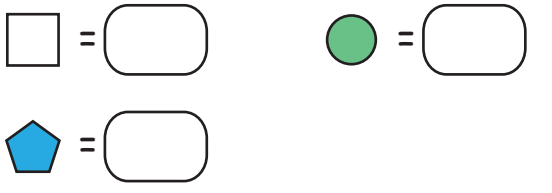

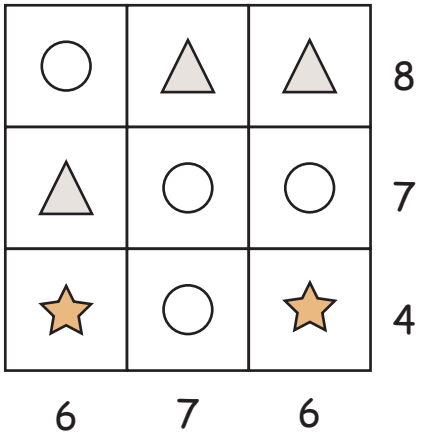

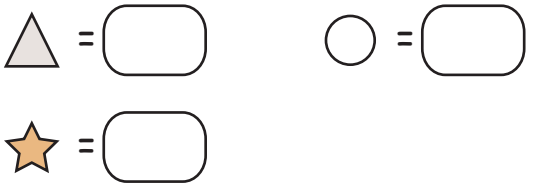

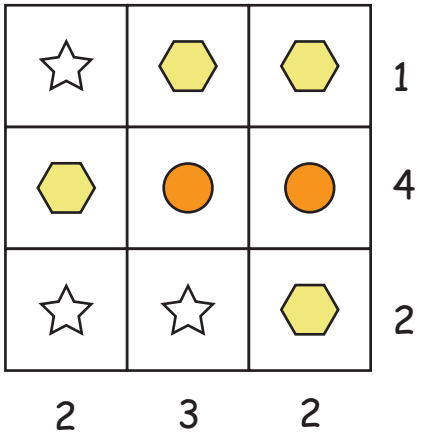

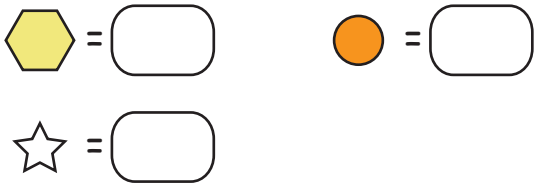

Given the sums of each row and column, find the value of the shapes.

copyright: www.mathinenglish.com

Answers

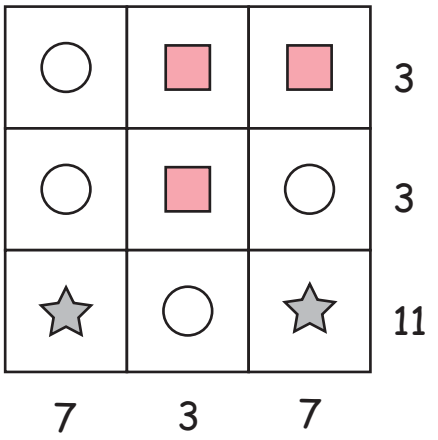

Given the sums of each row and column, find the value of the shapes.

☆ = 5 ■ = 1

○ = 1

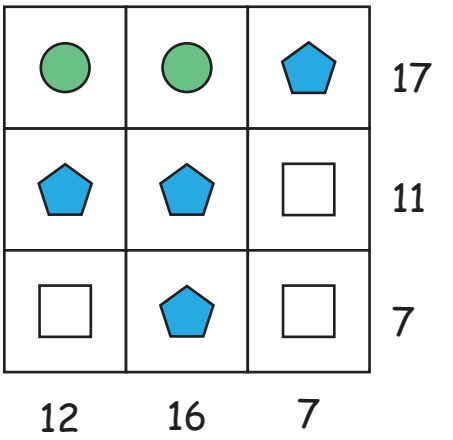

□ = 1 ● = 6

⬟ = 5

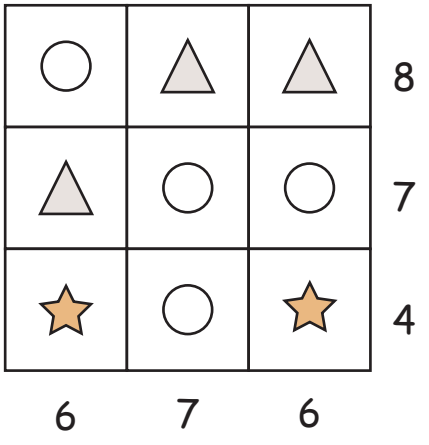

△ = 3 ○ = 2

★ = 1

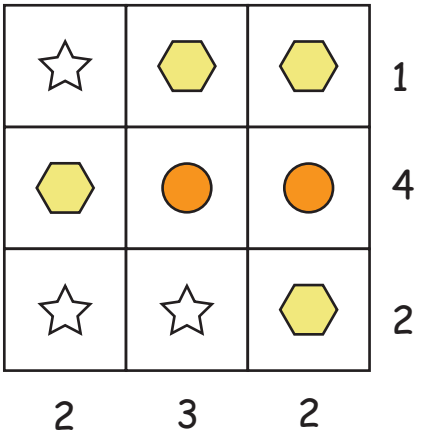

⬢ = 0 ● = 2

☆ = 1

copyright: www.mathinenglish.com