Shape Algebra Boxes

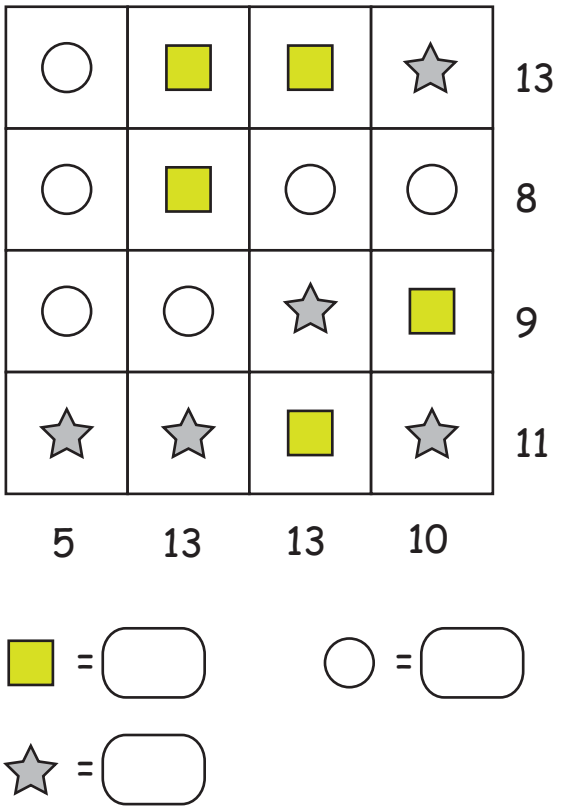

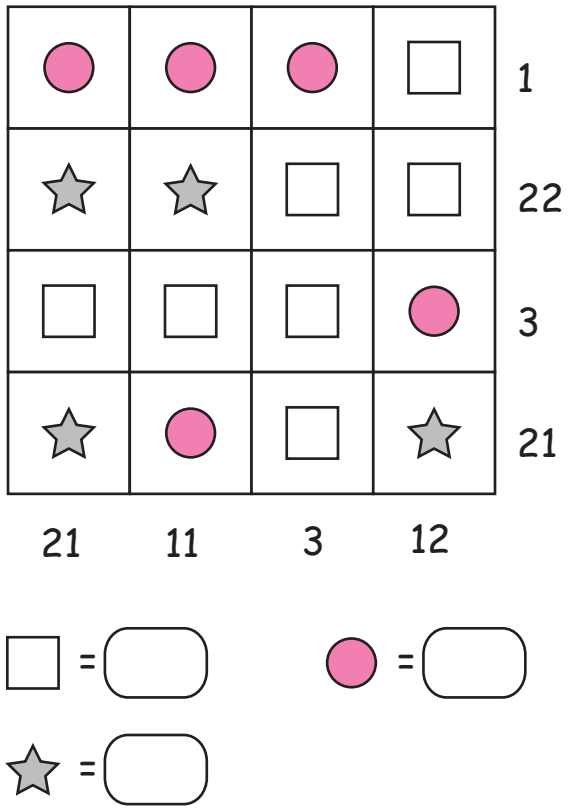

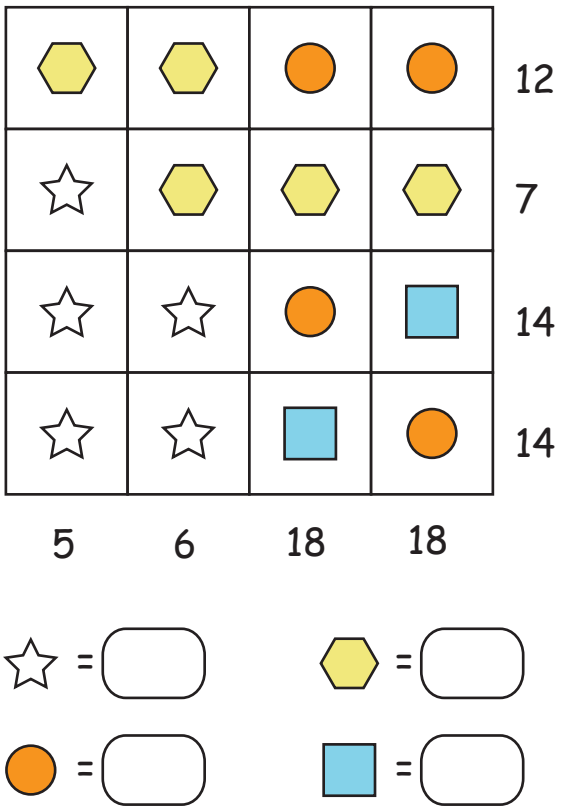

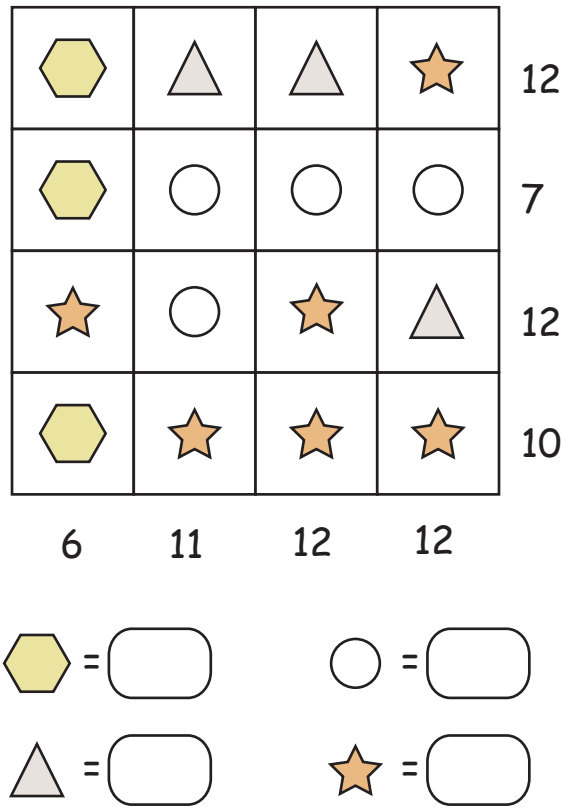

Given the sums of each row and column, find the value of the shapes.

copyright: www.mathinenglish.com

Answers

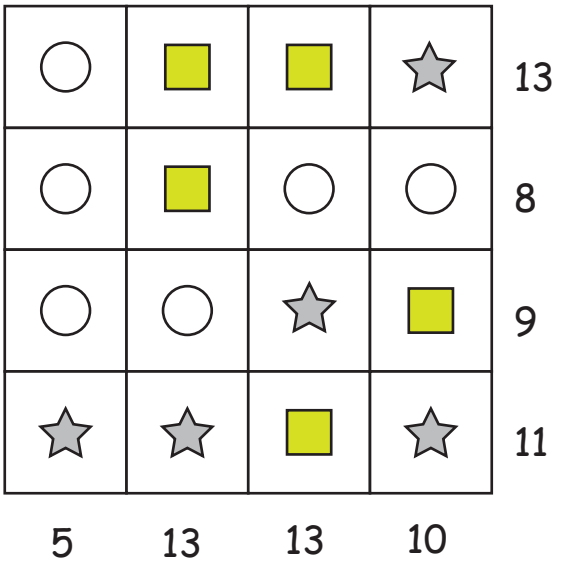

Given the sums of each row and column, find the value of the shapes.

= 5 = 1

= 2

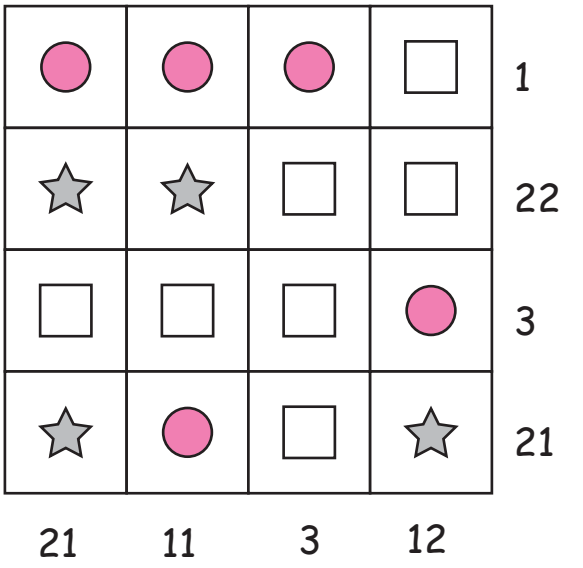

= 1 = 0

= 10

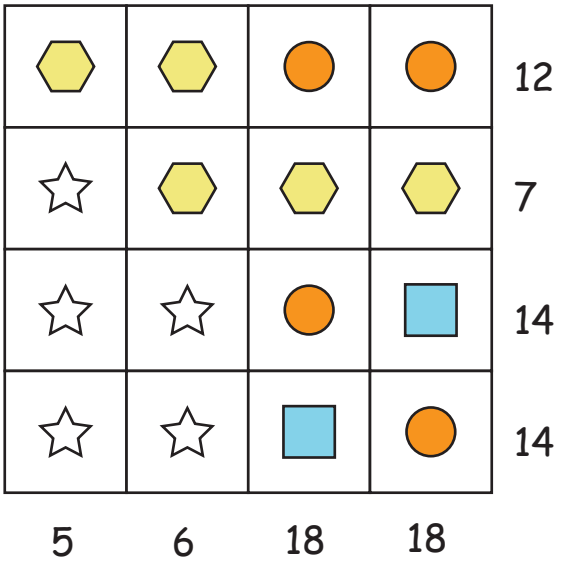

= 1 = 2

= 4 = 8

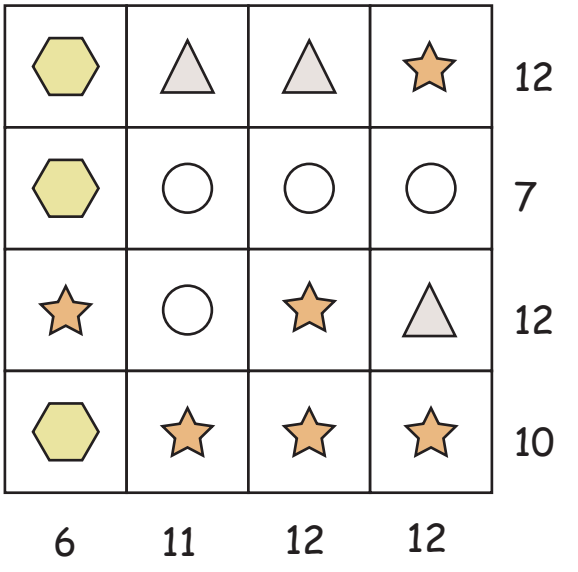

= 1 = 2

= 4 = 3

copyright: www.mathinenglish.com